Дробни числа

Запишете с десетична и обикновена дроб, оцветената част от квадратите.

a.

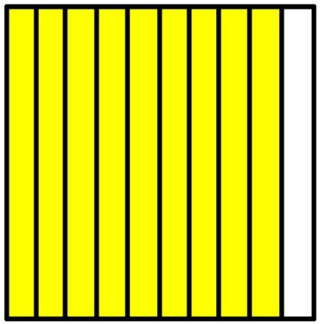

Пример: 0,9 $\frac{9}{10}$

b.

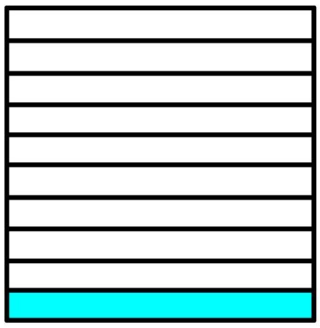

c.

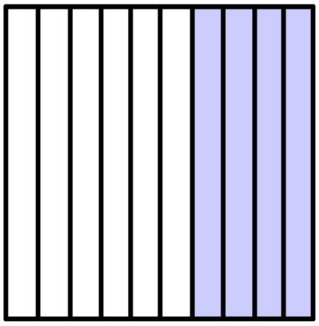

d.

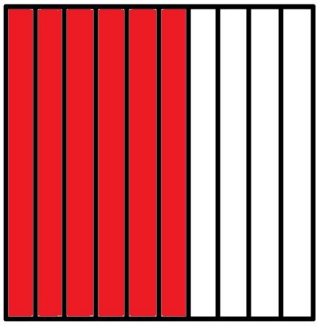

e.

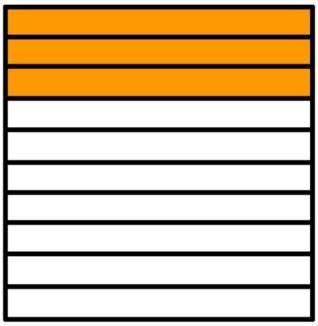

f.

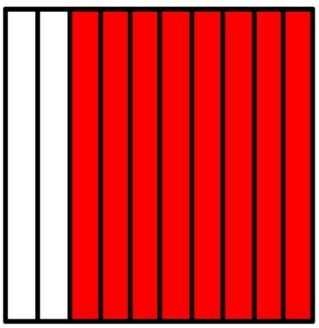

g.

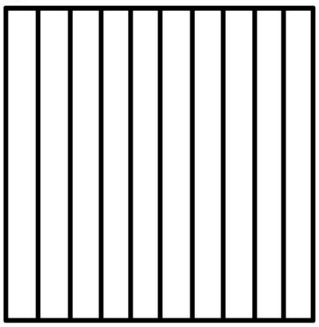

h.

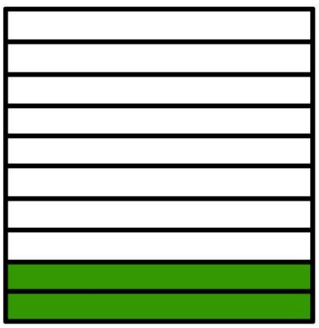

i.

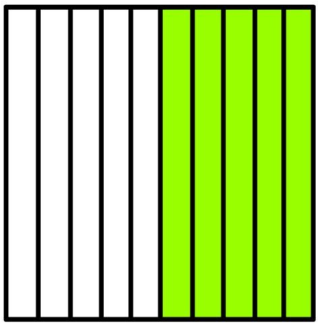

j.

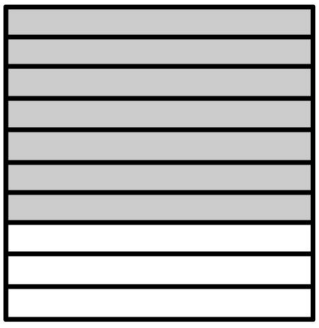

k.

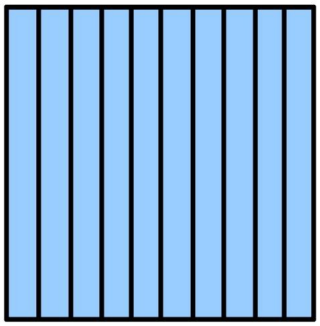

a.

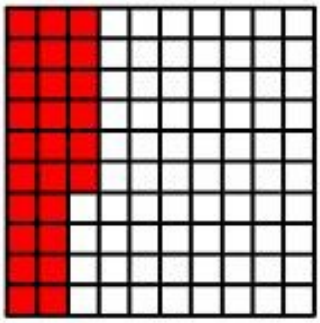

b.

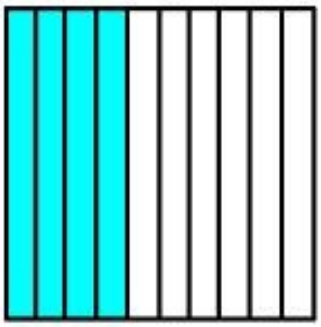

c.

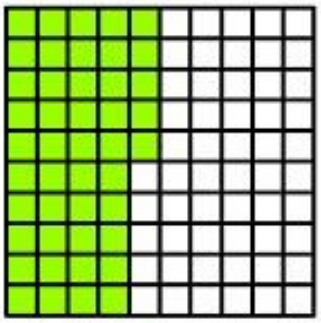

d.

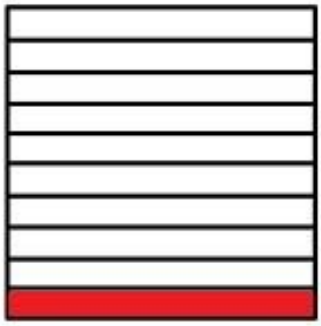

e.

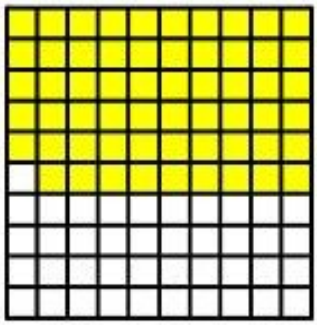

f.

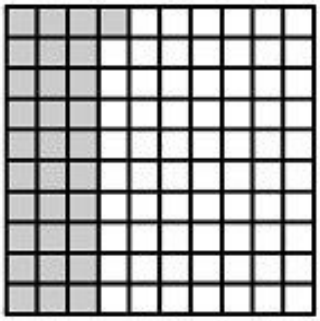

g.

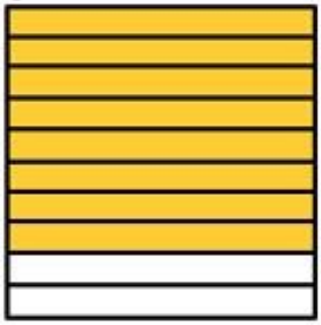

h.

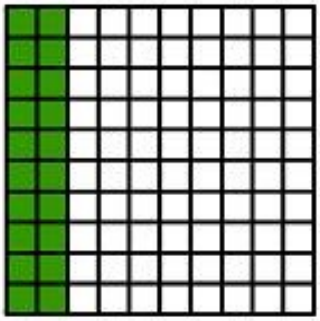

i.

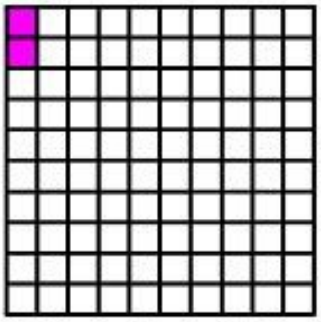

j.

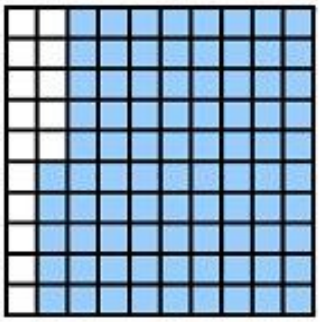

k.

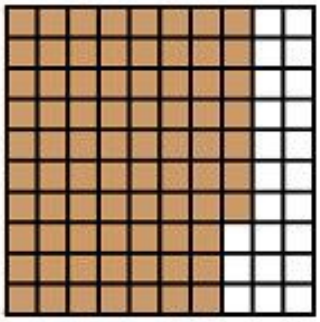

l.

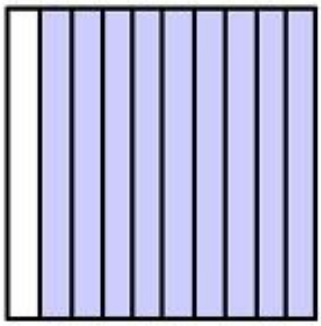

Подредба на десетични дроби

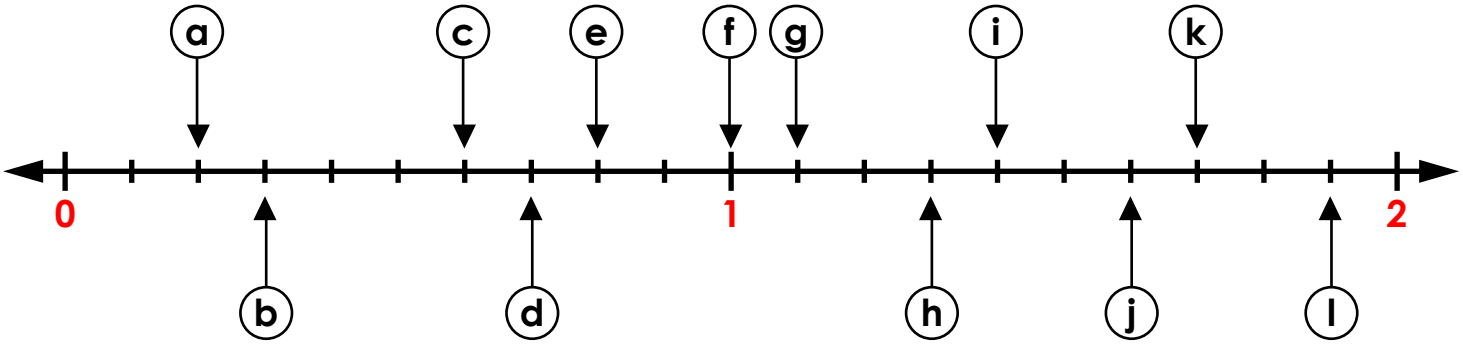

Запишете коя десетична дроб е посочена със съответната буква.

a. 0,2 b. _____ c. _____ d. _____

e. _____ f. _____ g. _____ h. _____

i. _____ j. _____ k. _____ l. _____

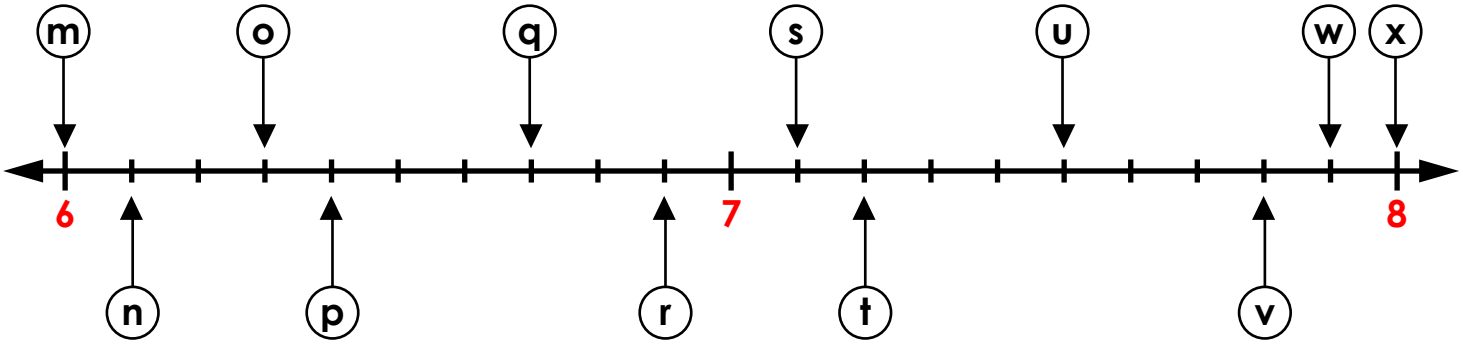

m. _____ n. _____ o. _____ p. _____

q. _____ r. _____ s. _____ t. _____

u. _____ v. _____ w. _____ x. _____